EYFS SPRING MATHS CHALLENGE

NAME _____

CAN YOU COMPLETE THE NUMBER BONDS TO 10?

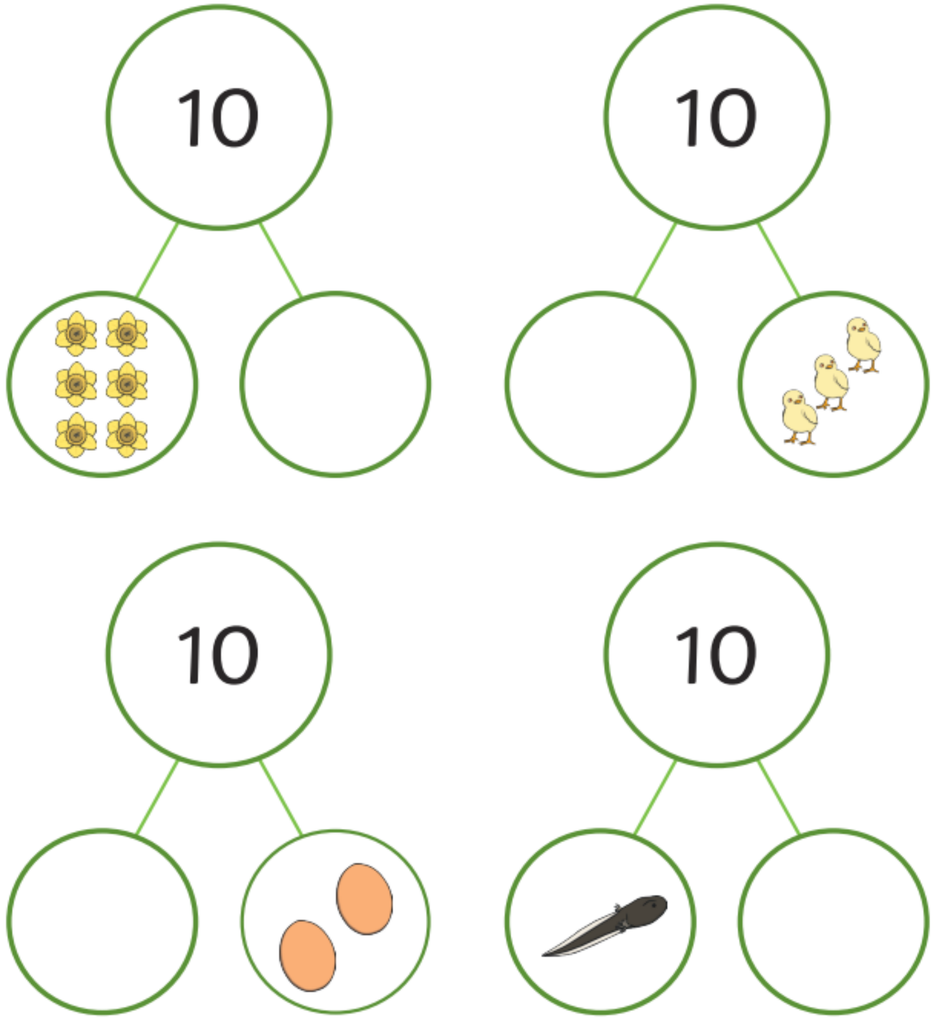

WHAT SHAPES CAN YOU SEE?

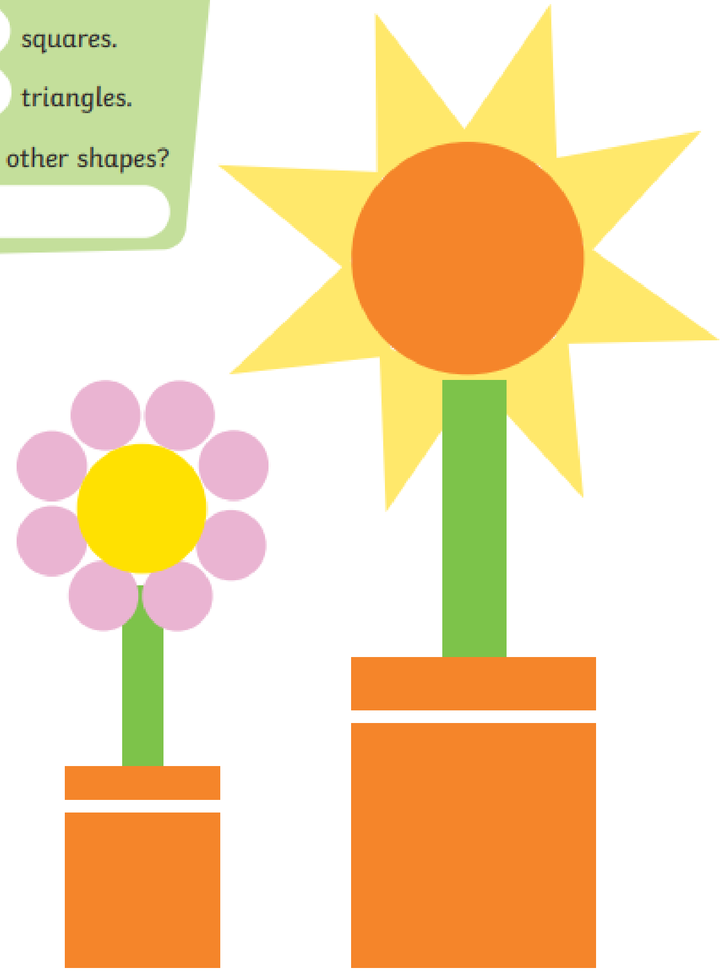

There are circles.

There are squares.

There are triangles.

Can you see any other shapes?

Spring Colour by Number

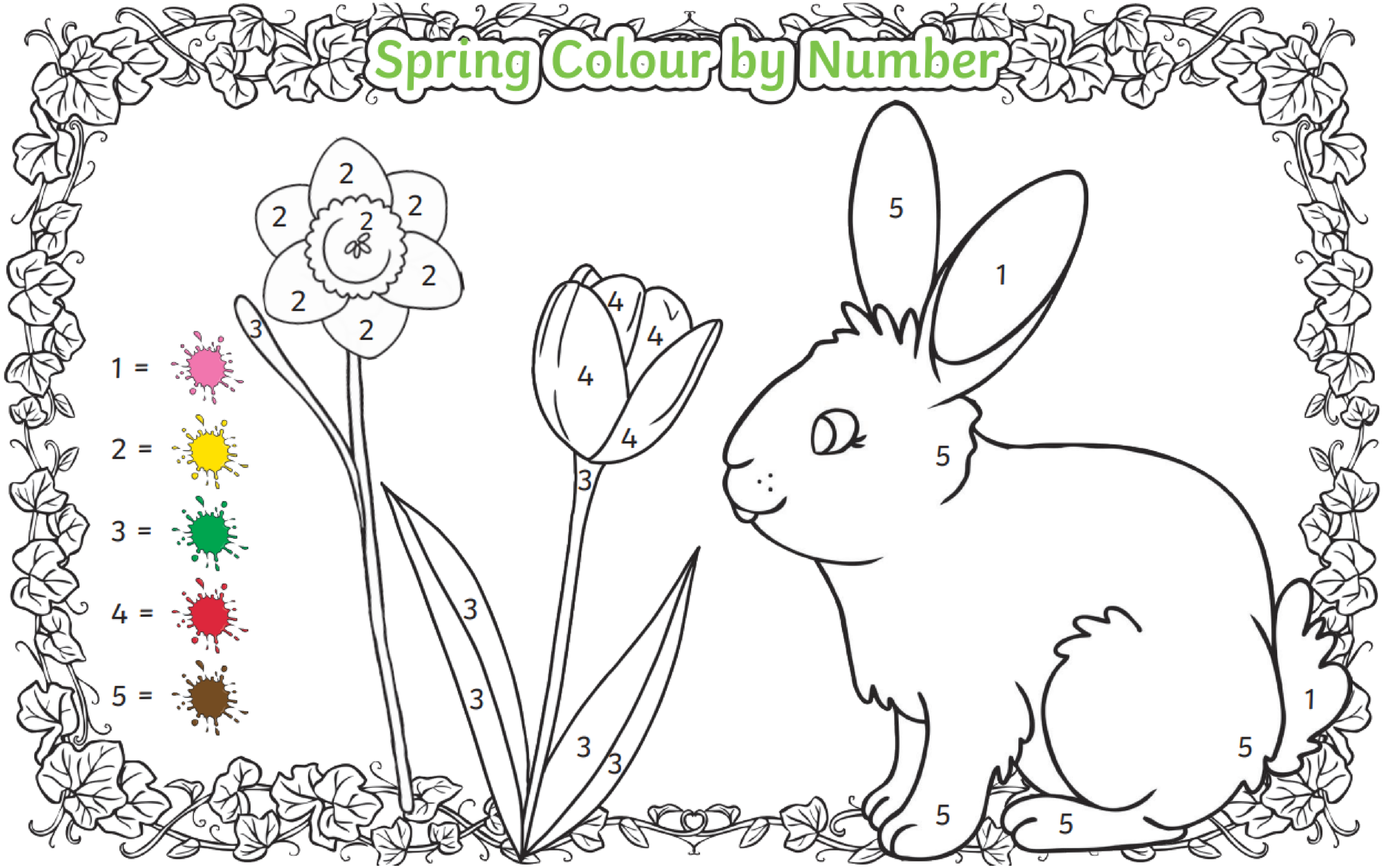